TEST SU

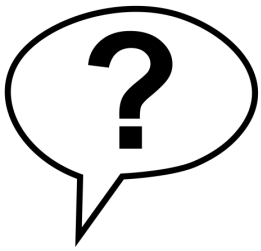

I FIUMI

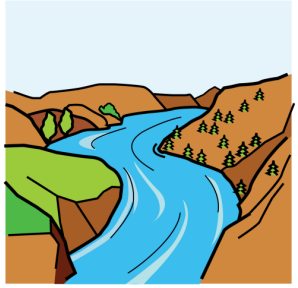

I FIUMI

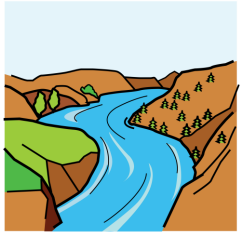

SONO

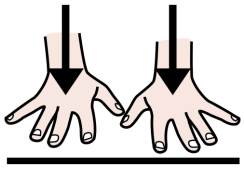

CORSI

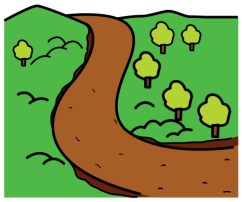

D'ACQUA

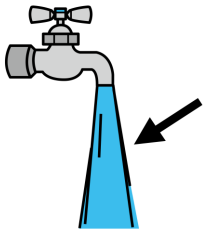

DOVE

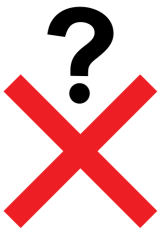

HANNO ORIGINE

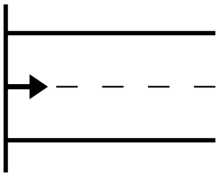

I FIUMI

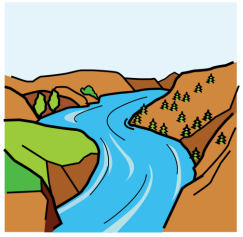

COSA

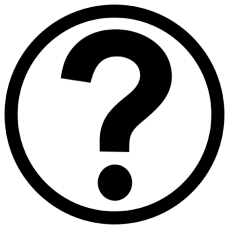

ATTRAVERSANO

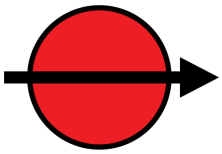

IN

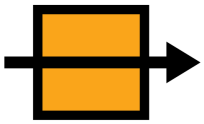

PIANURA

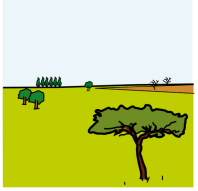

IL FIUME

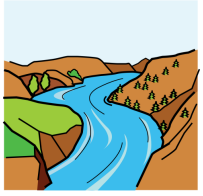

E'

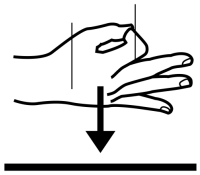

DOVE

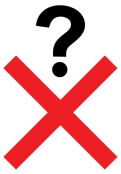

FINISCE

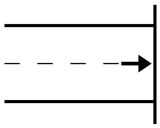

IL FIUME

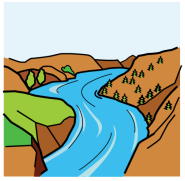

COME

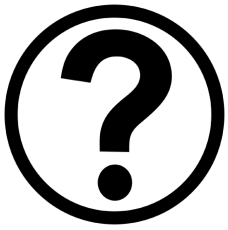

SI CHIAMA

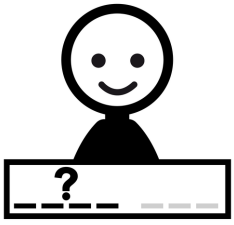

IL CORSO

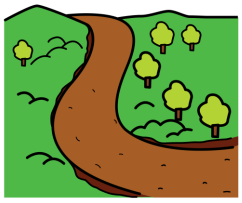

DEL FIUME

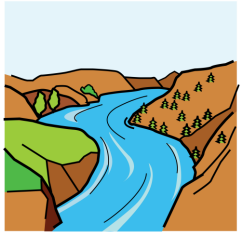

IN

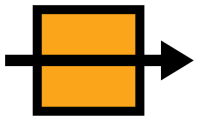

MONTAGNA

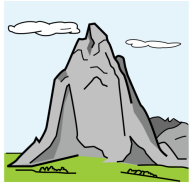

IL FIUME

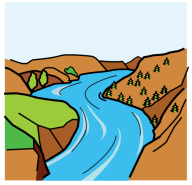

E'

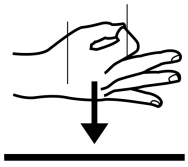

COME

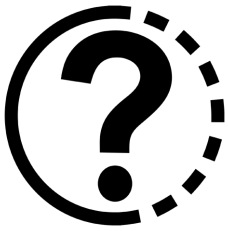

FINISCE

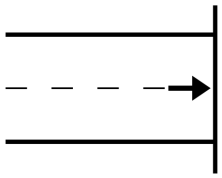

IL FIUME

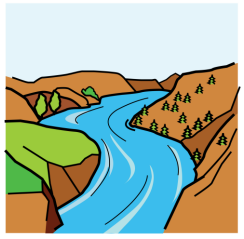

RISPOSTE

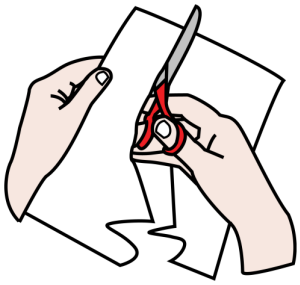

MONTAGNA

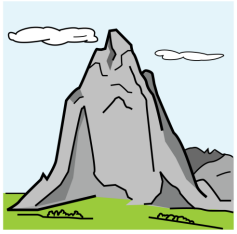

PIANURA

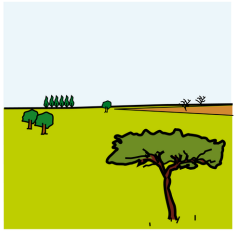

COLLINA

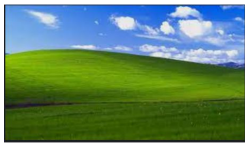

SORGENTE

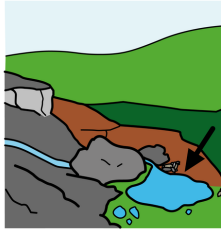

GHIACCIAIO

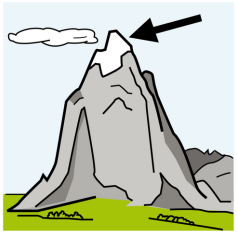

LAGO

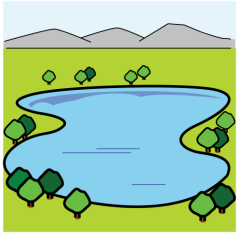

PERENNI

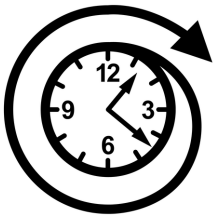

FIUME

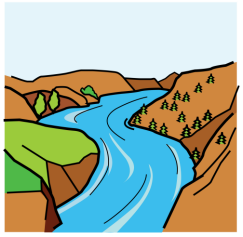

PIU' GRANDE

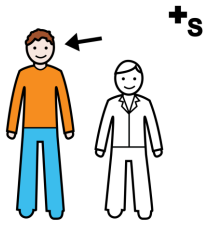

PICCOLO

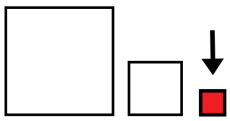

GRANDE

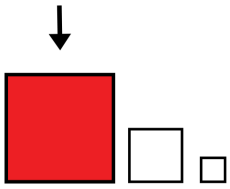

VELOCE

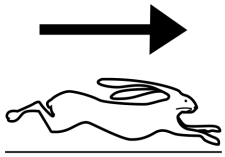

LENTO

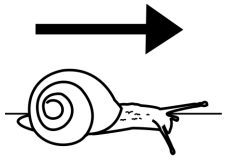

LETTO

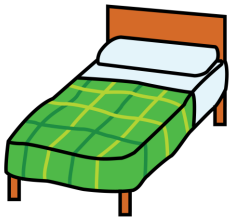

DELTA

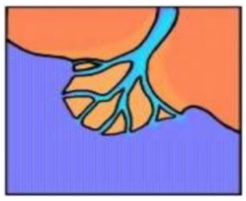

ESTUARIO

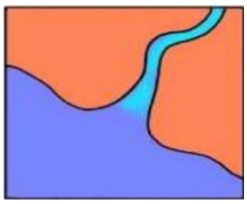

MARE

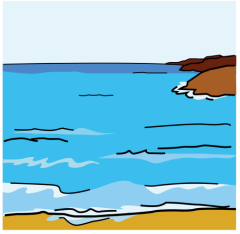

LAGO

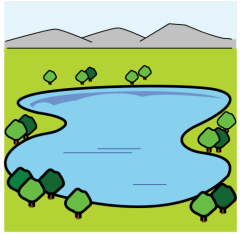