© www.baby-flash.com

Il numero 9

COMPLETA LA SCHEDA

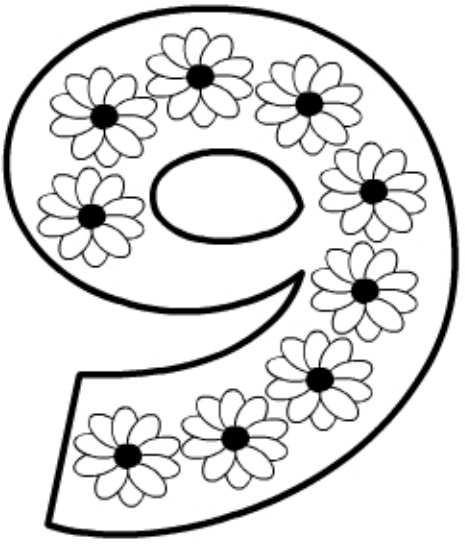

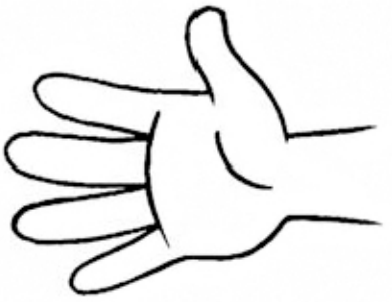

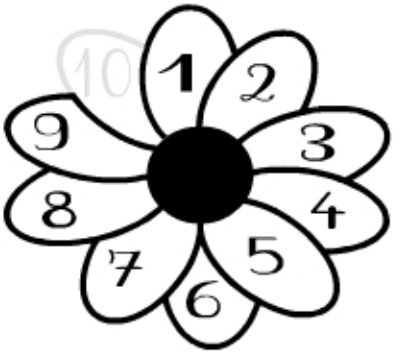

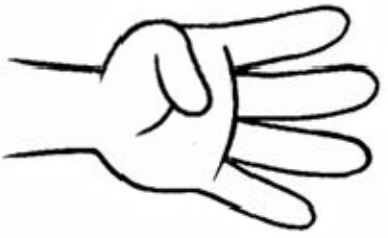

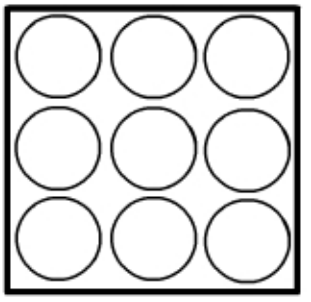

9	9	9	9	9
nove	nove	nove		
nove	nove	nove		
NOVE	NOVE	NOVE		